Name: _____

Date: _____

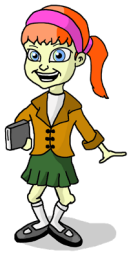

Area of Rectangles

Section A: *Determine the area of the rectangles and squares. Remember to give the units in in.², ft.², or yd.².*

Example:

1)

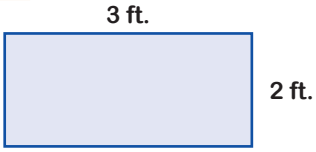

Area: 3 x 2 = 6 ft.² _____

2)

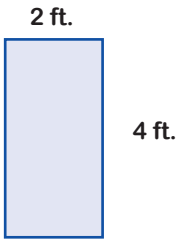

_____

3)

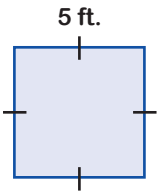

_____

4)

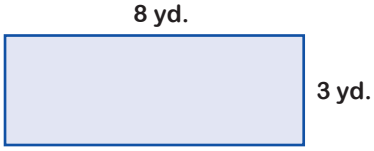

_____

5)

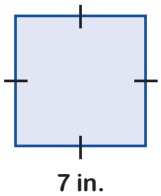

_____

6)

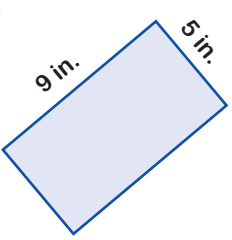

_____

Section B: *Check the rectangle or square with the largest area.*

1)

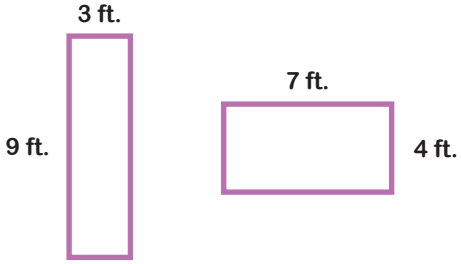

2)

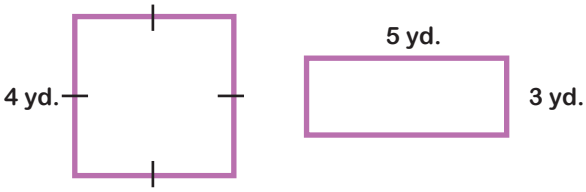

3)

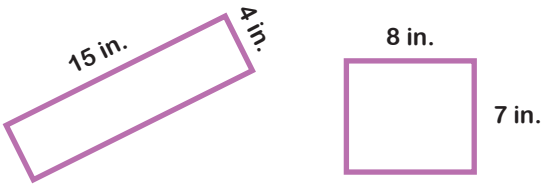

4)

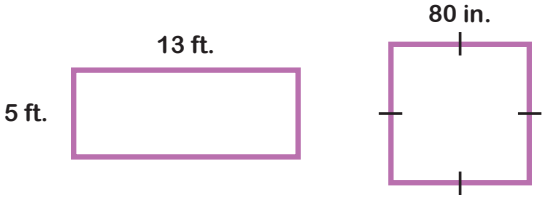

Section C: *Find the missing measurement for these rectangles and squares.*

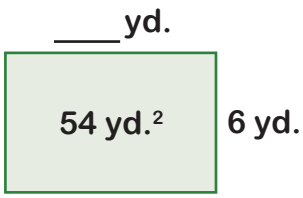

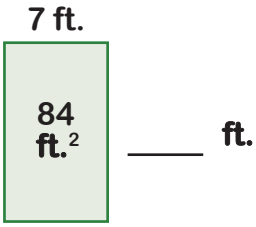

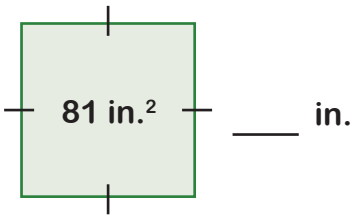