Name: _____

Date: _____

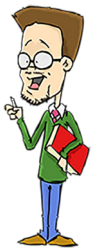

Recognizing Money
ANSWERS

Section A: *Write down the value of the coins.*

Example:			
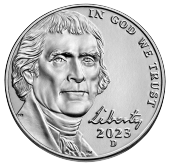	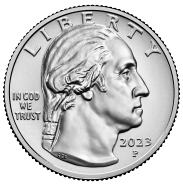	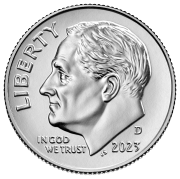	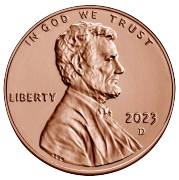
5¢	25¢	10¢	1¢

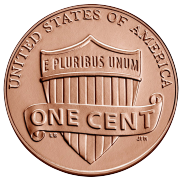	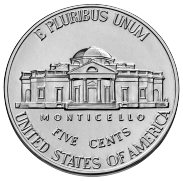	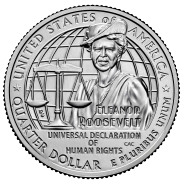	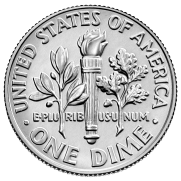
1¢	5¢	25¢	10¢

Section B: *Write down the amount of money in each purse in pence.*

Example:	
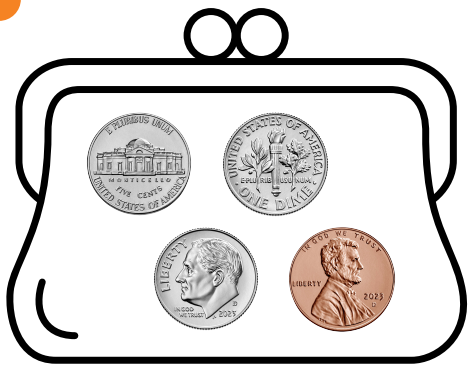	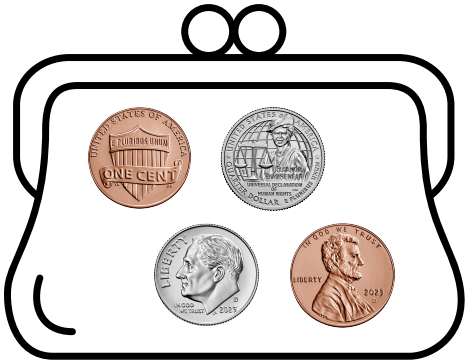
26¢	37¢

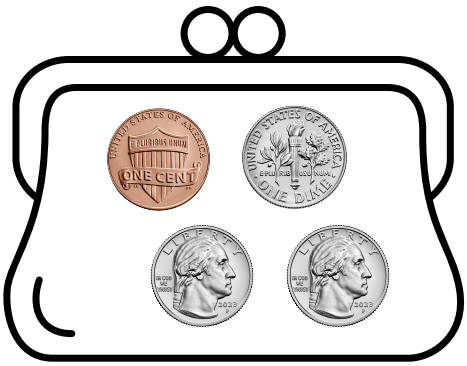	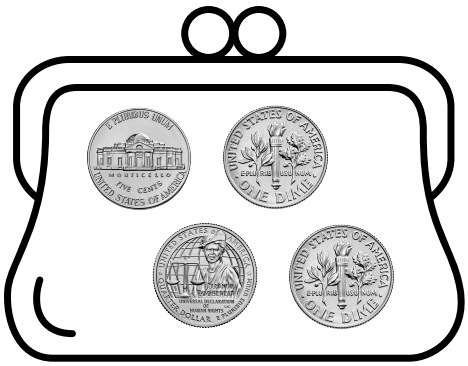
61¢	50¢

Recognising Money
ANSWERS

Section C: *Write down the amount of money using a dollar sign.*

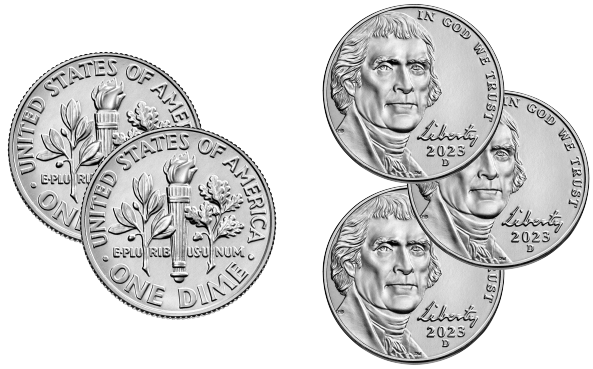

$0.36

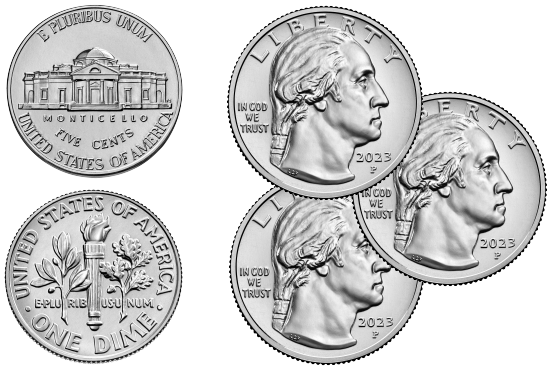

$0.90

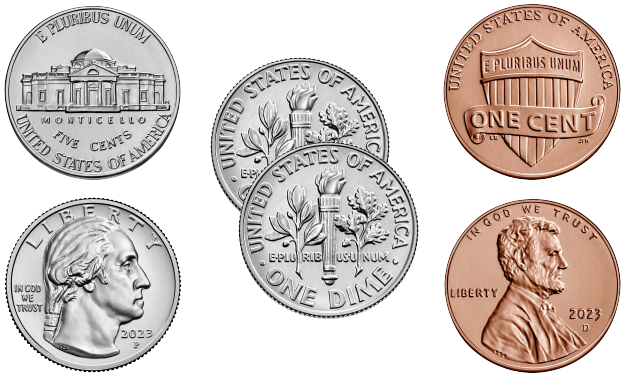

$0.52

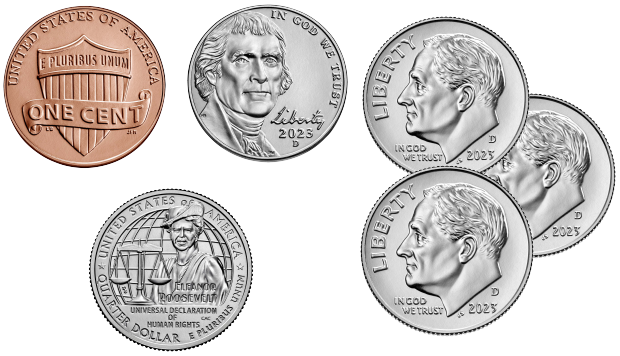

$0.61

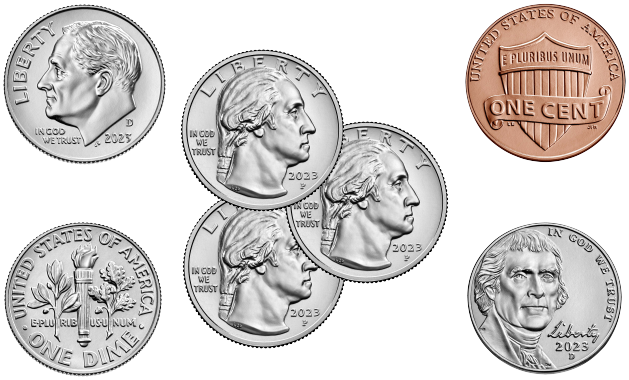

$1.01

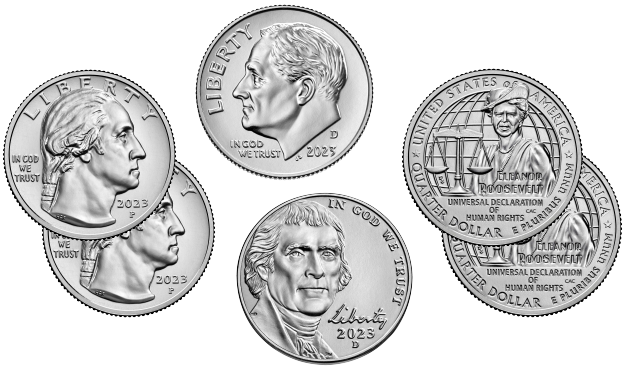

$1.15