L4
Grade: 2
Progression: Medium

Congruence (A)

ANSWERS

Section A

For each question, tick the shapes that are congruent to shape 1.

1)

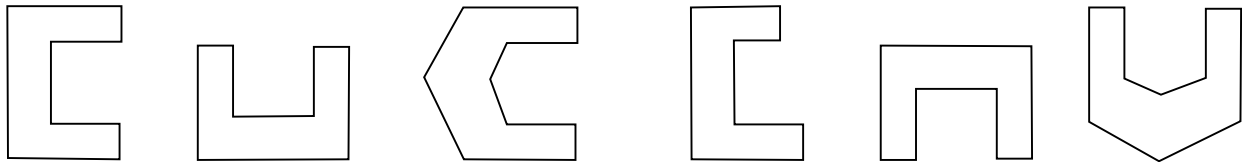

Shape 1 | Shape 2 ✓ | Shape 3 | Shape 4 | Shape 5 ✓ | Shape 6

2)

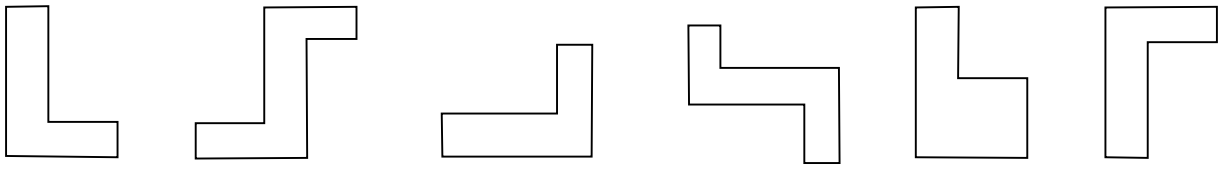

Shape 1 | Shape 2 | Shape 3 ✓ | Shape 4 | Shape 5 | Shape 6 ✓

3)

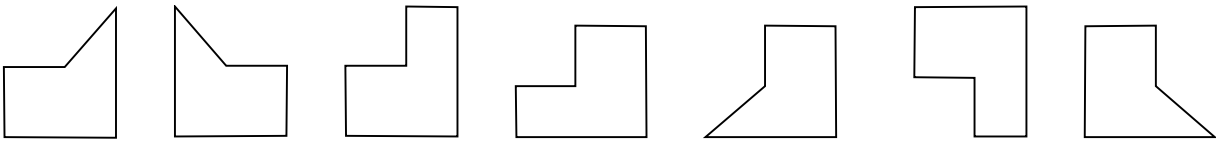

Shape 1 | Shape 2 ✓ | Shape 3 | Shape 4 | Shape 5 ✓ | Shape 6 | Shape 7 ✓

Section B

Finish off each drawing so that it is congruent to the shape above it.

1)

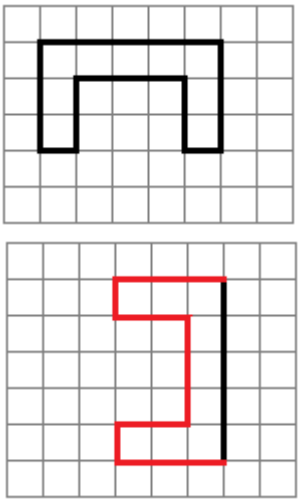

2)

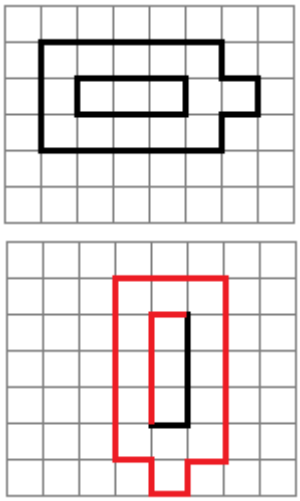

3)

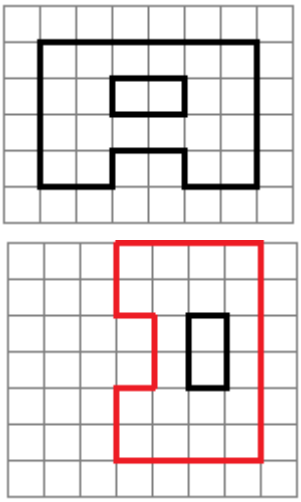

4) **5)** **6)** **7)**

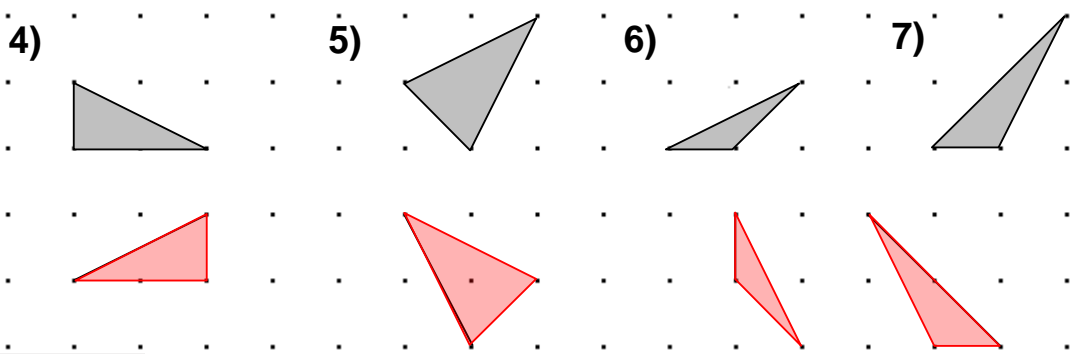

© Visual Ma
www.cazoommaths.com